# Spring 2 Week 2 Maths task 2 – Parallel and Perpendicular

Remember:

parallel = (never meet), perpendicular T (meet at a right angle)

## Consolidate

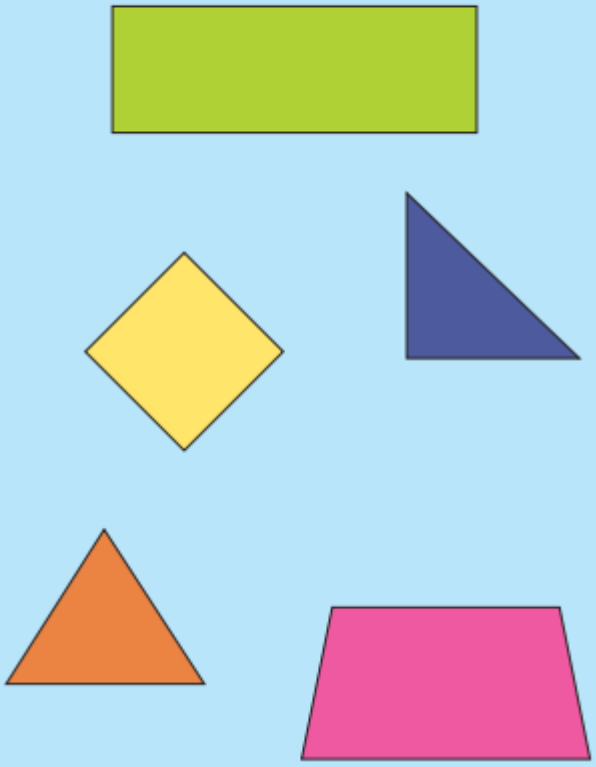

Here are some 2D shapes.

Tick the shapes that have perpendicular lines.

## Core

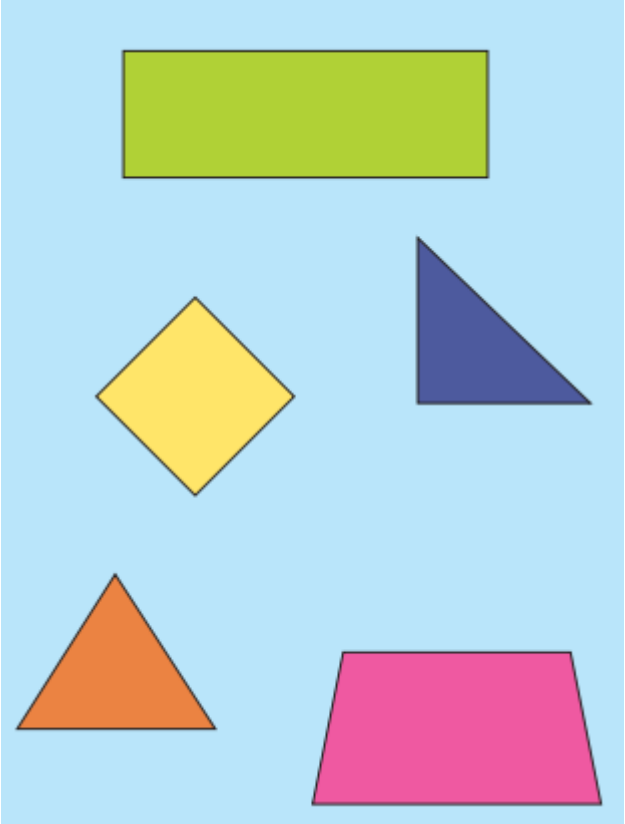

Now tick the pairs of parallel lines

## Extend

The diagram shows a shaded octagon on a square grid.

Line **A** joins two vertices of the octagon.

Join two other vertices to draw a line **parallel** to line **A**.

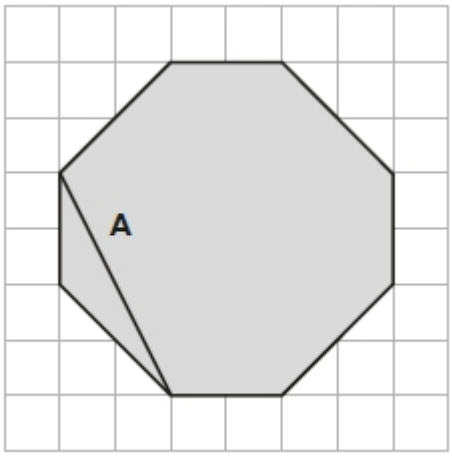


Join two vertices to draw a line **perpendicular** to line **A**.

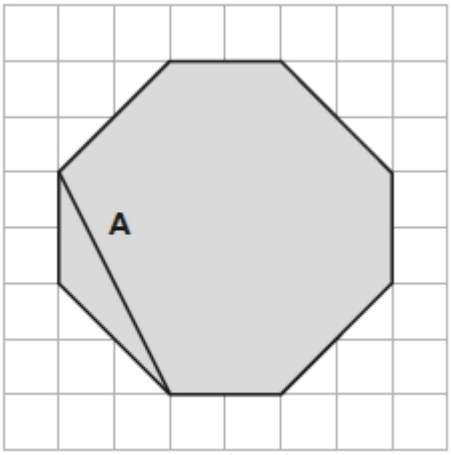


Top tip: try turning the paper so that line A is horizontal.